Application Note 804: Sep 17, 2001

Finding the Thevenin Equivalent Circuit for the EPOT-Based Offset Resistor Network

Additional Information: EPOT Applications: Offset Adjustment in Op-Amp Circuits

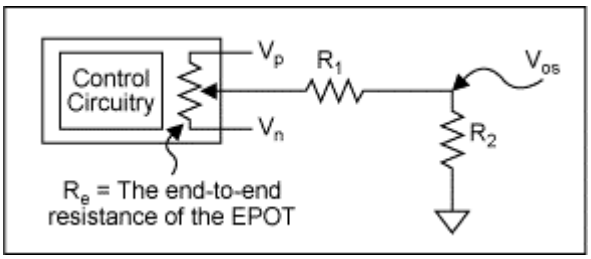

Figure 1.

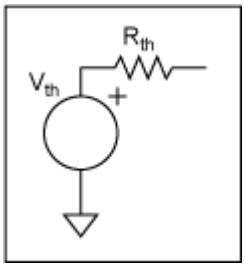

Figure 2.

Note 1: In this analysis, N = (Current EPOT setting)/(total number of taps). In other words, for a 32 tap EPOT, a setting of 8 makes N = 0.25.

To model the network shown below in Figure 1 as the Thevenin equivalent shown below in Figure 2, find the Thevenin Voltage (V_{th}) and the Thevenin Resistance (R_{th}). In this case, V_{th} is the same as V_{os} (with no external load present) and R_{th} is the resistance looking back from V_{os} with the voltage sources shorted out. Start by replacing the EPOT with its Thevenin equivalent and then substitute that replacement into the original network.

Note 2: V_p = the positive supply voltage and V_n = the negative supply voltage
Note 3: V_{pot} = the voltage at the wiper of the EPOT

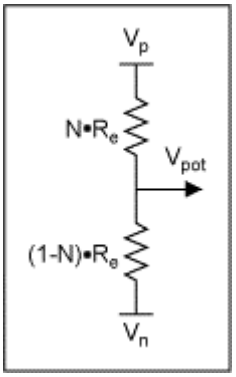

Figure 3.

$$V_{pot} = V_p - \left[N \bullet R_e \bullet \frac{(V_p - V_n)}{R_e}\right] \qquad (1)$$

$$V_{pot} = V_p - [N \bullet (V_p - V_n)]$$

To find the EPOT's equivalent resistance (R_{pot}), short out the sources, i.e. it's just the two resistances in parallel.

$$\frac{1}{R_{pot}} = (N \bullet R_e) \parallel [(1-N) \bullet R_e] = \frac{(1-N) \bullet R_e + N \bullet R_e}{N \bullet (1-N) \bullet R_e \bullet R_e} \qquad (2)$$

$$R_{pot} = N \bullet (1-N) \bullet R_e$$

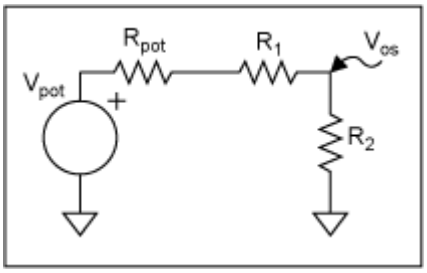

Figure 4.

The final step is to substitute the Thevenin circuit for the EPOT into the original circuit and find the overall Thevenin replacement.

$$V_{os} = \frac{V_{pot} \bullet R_2}{R_{pot} + R_1 + R_2} = \frac{\{V_p - [N \bullet (V_p - V_n)]\} \bullet R_2}{N \bullet (1-N) + R_1 + R_2} \qquad (3)$$

$$R_{th} = (R_{pot} + R_1) \parallel R_2 = (N \bullet (1-N) + R_1) \parallel R_2 \qquad (4)$$

September 2001

MORE INFORMATION

MAX4165: QuickView -- Full (PDF) Data Sheet (240k) -- Free Sample